Class 10 Maths

Facts

You need to practise your timetables and other number facts regularly, as we do in school.

You can use Times Table Rock Star like we do in school. The link is -
https://play.ttrockstars.com/auth

You can also use Numbots which uses the same login as Times Table Rock Star -
https://play.numbots.com/#/account/search-school

Maths

This week I am giving you calculations to answer and some varied fluency questions to answer using the vertical method for subtraction.

Monday:

1. 7821 - 3452
2. 9432 - 3256
3. 4569 - 1286
4. 6589 - 2315

Tuesday:

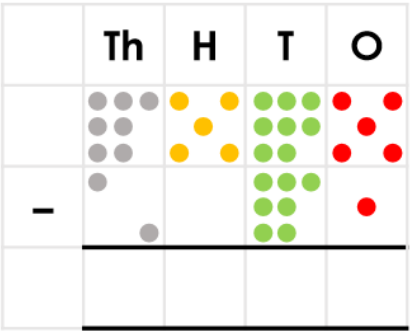

Complete the calculation below.

True or false?

	Th	H	T	O
	9	4	2	6
–		3	0	4
	9	1	2	2

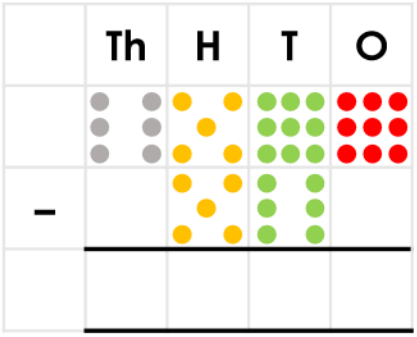

Complete the calculation below.

True or false?

	Th	H	T	O
	8	8	9	5
–	1	3	9	2
	7	5	9	3

Wednesday

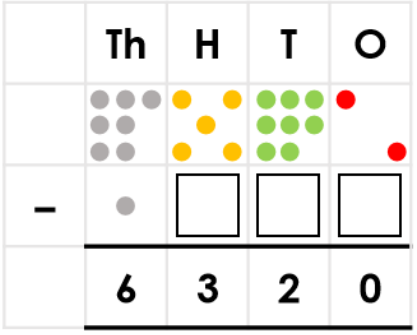

Draw the missing counters.

Use the <, > or = symbol to complete the number sentence below.

	Th	H	T	O
	5	6	7	2
–	1	0	7	1

5,672 – 1,071 ☐ 4,601

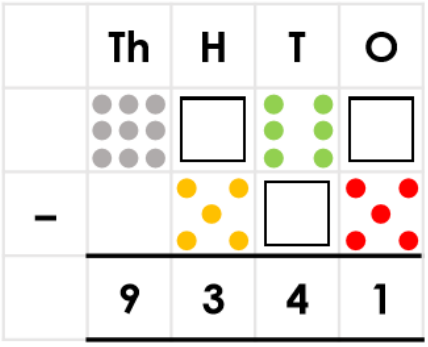

Draw the missing counters.

Use the <, > or = symbol to complete the number sentence below.

	Th	H	T	O
	7	8	0	2
–	2	5	0	2

5,672 – 1,071 ☐ 5,299

Thursday:

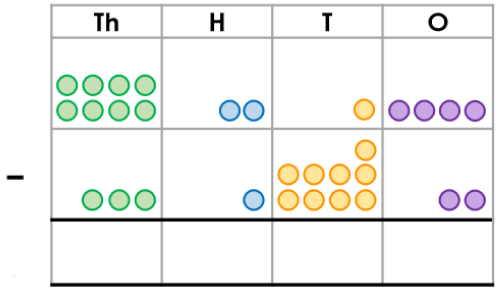

True or false? The difference between 8,214 and 3,192 is 5,022.

Circle the correct answer to the question below.

	6	8	9	4
–	5	2	3	9

A. 1,665 B. 1,655 C. 1,656

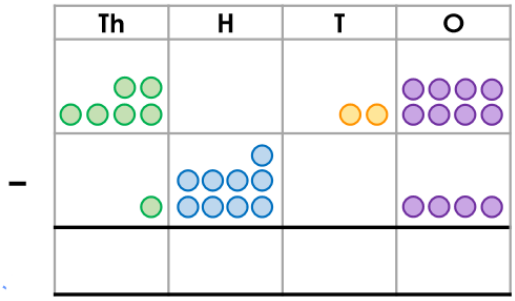

True or false? The difference between 6,028 and 1,904 is 5,924.

Circle the correct answer to the question below.

	7	6	8	2
–		3	9	0

A. 7,392 B. 7,312 C. 7,292

Friday:

Complete the calculation below.

	2	5	4	3
–	1	0	2	7

Complete the calculation below.

	5	9	2	1
–	2	5	7	1

If Sunil has 3,465 marbles and he gives 1,074 of them to Tom, how many marbles does he have left?

	3	4	6	5
–	1	0	7	4

If Maggie has 4,825 beads and she gives 2,913 of them to Bea, how many beads does she have left?

	4	8	2	5
–	2	9	1	3